Can you add the Spring objects and find the answer? Write the number sentences under the pictures.

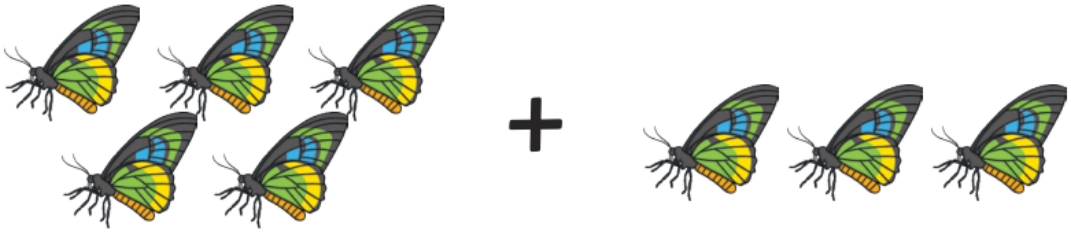

+ = ☐

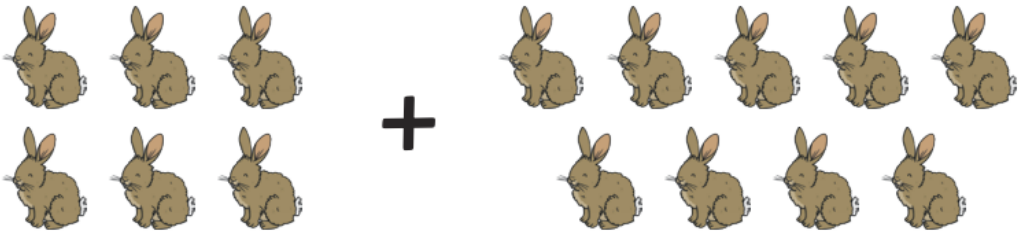

+ = ☐

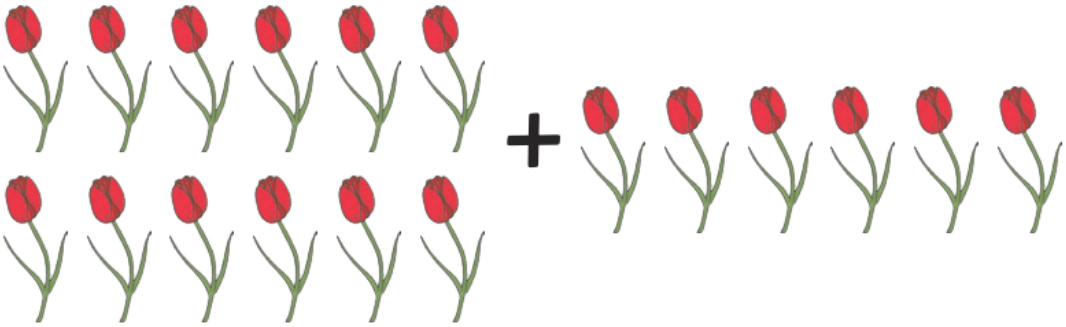

+ = ☐

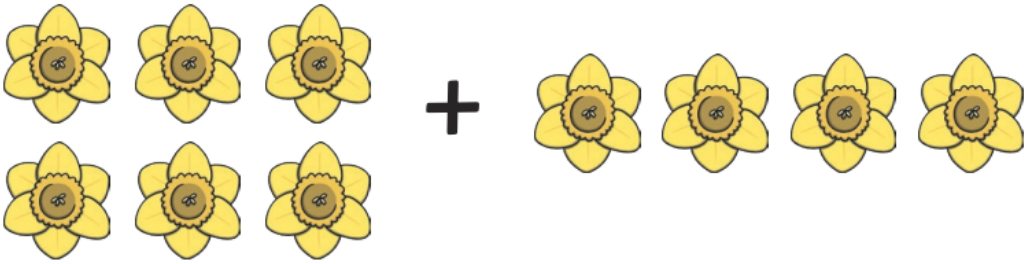

+ = ☐

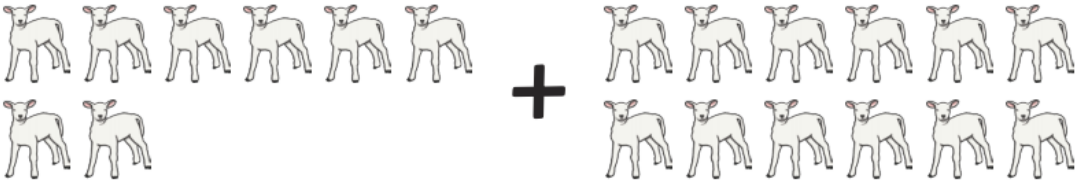

+ = ☐

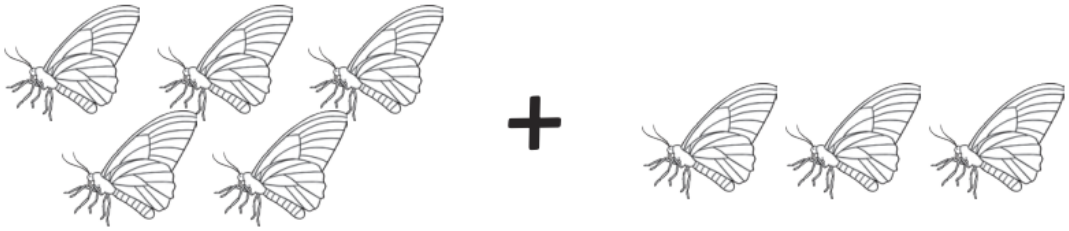

+ = **8**

5 + 3 = 8

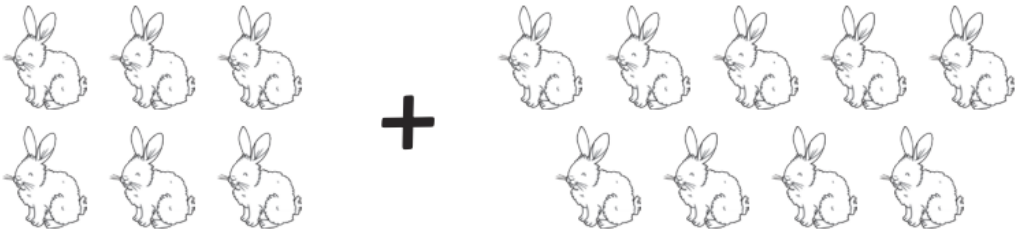

+ = **15**

6 + 9 = 15

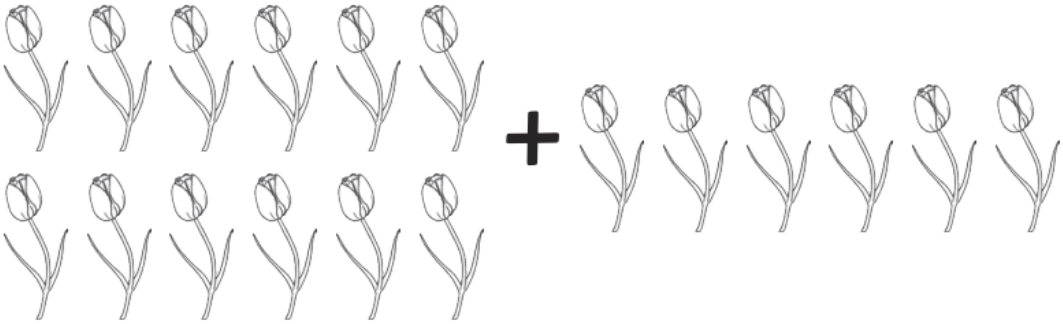

+ = **18**

12 + 6 = 18

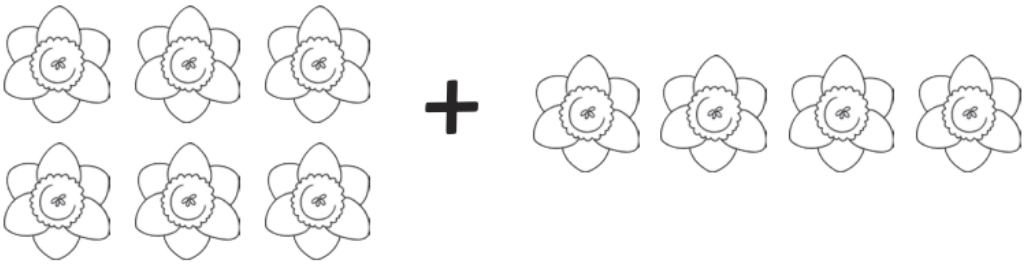

+ = **10**

6 + 4 = 10

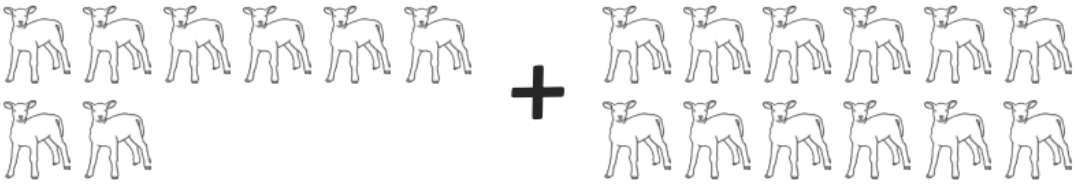

+ = **20**